Name: _____

Proving Parallel Lines

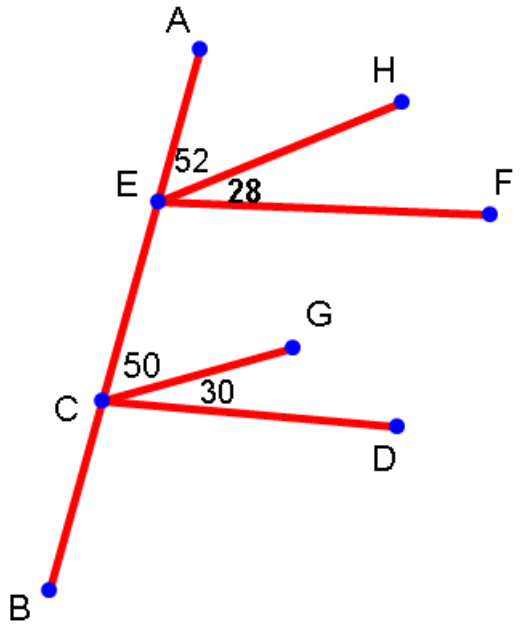

A) 1) State which segments (if any) are parallel? State the postulate or theorem that justifies your answer.

B) Name the pairs of parallel lines or segments, verify your answer

2)

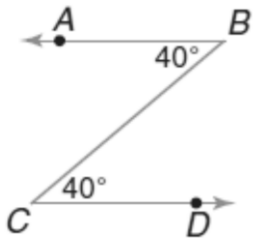

3)

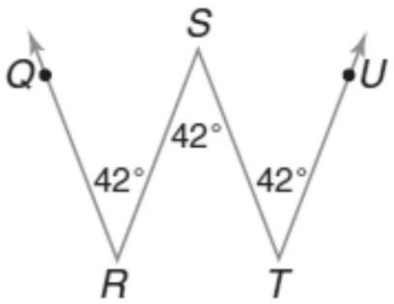

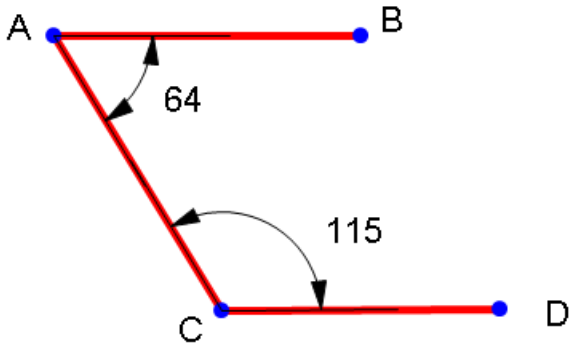

C) 4) Given the diagram below, is $\overleftrightarrow{AB} \square \overleftrightarrow{CD}$

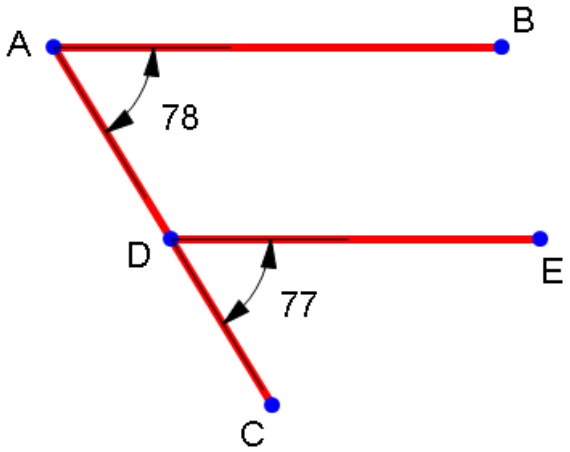

D) 5) Given the diagram below, is $\overleftrightarrow{AB} \square \overleftrightarrow{ED}$