Name: _____

AAS, HA, LL and HL Theorems

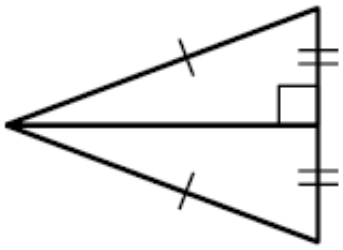

A) 1) Determine which postulate can be used to prove that the triangles are congruent. If it is not possible to prove that they are congruent, write *not possible*.

B) What additional information do you need to prove each pair of triangles congruent by the HL Theorem?

2)

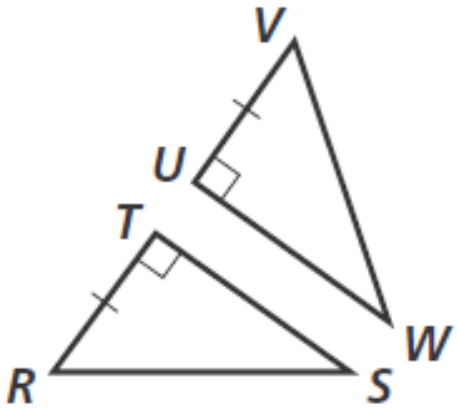

3)

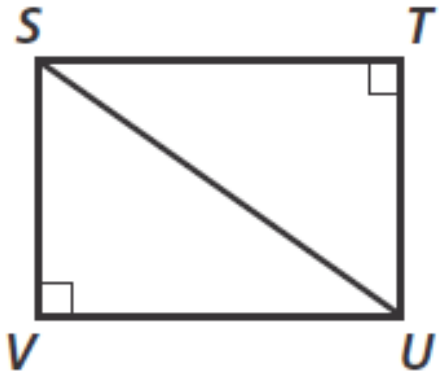

4)

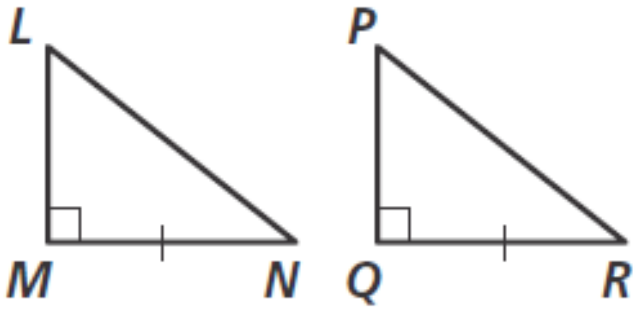

5)

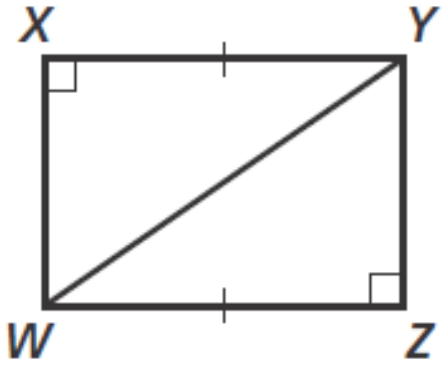