Regrouping for Addition

Add 34 and 29

	Tens	Ones
34	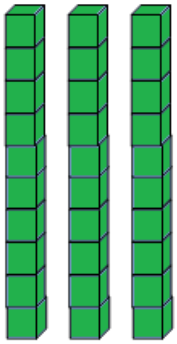	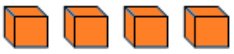
29	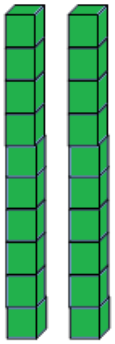	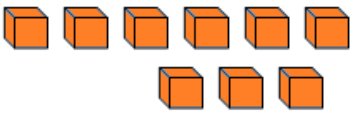

You can make a ten, so regroup

	Tens	Ones
34+29	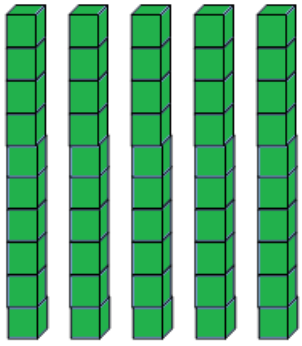	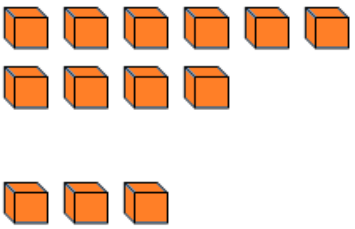

So the sum will be:

	Tens	Ones
63	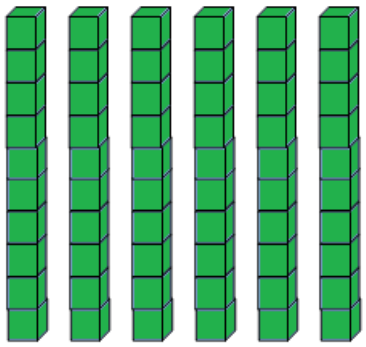	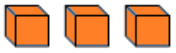

6 tens 3 ones

63

My Real Life

Examples:

Count on to add. Write the number sentence.

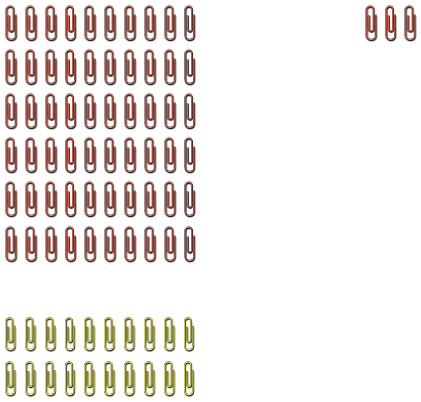

A) There are 63 paper clips on the table. Amer puts 20 more on the table how many paper clips are there in all?

63 + 20 = 83 paper clips

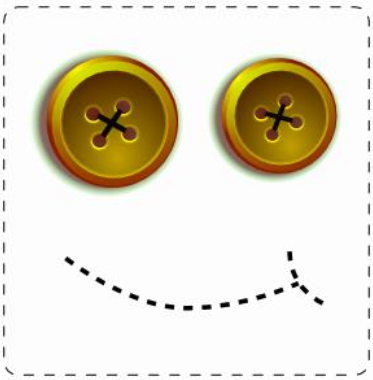

B) Nadine has 31 buttons. Her mother gives her 2 more. How many buttons does Nadine have in all?

31 + 2 = 33 buttons