Read a Bar Graph

A bar graph uses bars to show amounts

Examples:

A) Use the bar graph.

Kinds of Toys

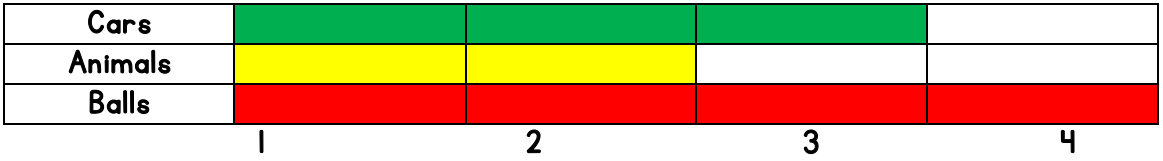

1) How many of toys are cars?
__3__ cars

2) Which kind of toys is there the most of?
__Balls__

3) Which kind of toy is there the fewest of?
__Animals__

B) Look at the Bar and tell how many.

Book Reading this Week

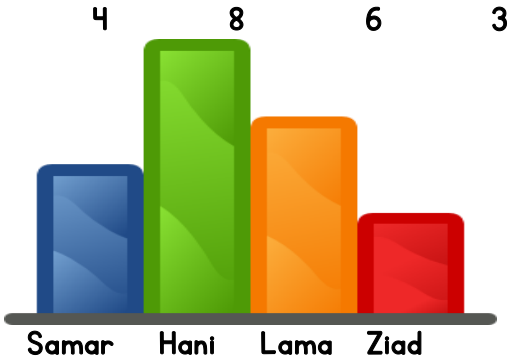

4) How many books did Lama read?
__6__ books

5) Who read the most books?
__Hani = 8 books__

6) Who read the least books?
__Ziad = 3 books__

7) How many more books did Hani read than Samar?
__8 - 6 = 2 books__

My Real Life

Number of cookies eaten

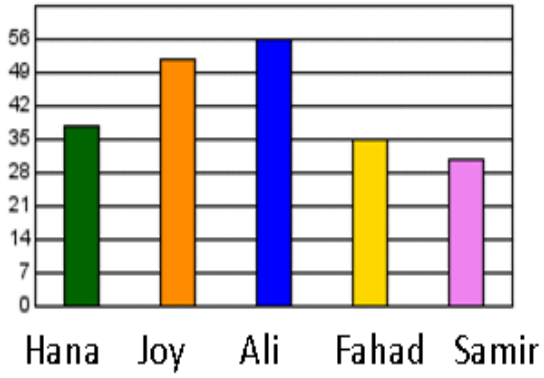

1) How many cookies did Hana eat?
   Hana ate 36 cookies

2) How many cookies did Ali eat
   Ali ate 50 cookies

3) How many cookies did Fahad eat?
   Fahad ate 35 cookies

4) Who ate more Samir or Ali?
   Samir ate 30 cookies.
   Ali ate 50 cookies
   Ali ate more cookies

5) Who ate more Joy or Fahad?
   Joy ate 51 cookies.
   Fahad ate 35 cookies
   Joy ate more cookies