Model with Arrays

An array is a group of objects in rows and columns.

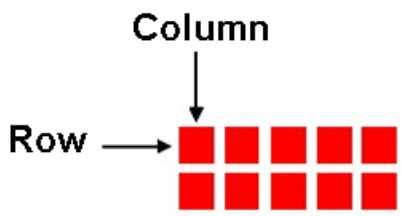

Write a multiplication sentence for each array.

There are 2 rows and 5 columns.

Count.

2 rows of 5 add up to 10.

So, the multiplication sentence is:

$2 \times 5 = 10.$

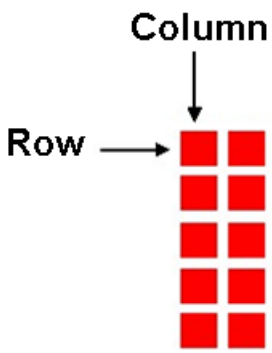

There are 5 rows and 2 columns.

Count.

5 rows of 2 add up to 10.

So, the multiplication sentence is:

$5 \times 2 = 10.$

Examples:

A- Write a multiplication sentence for each array.

1) 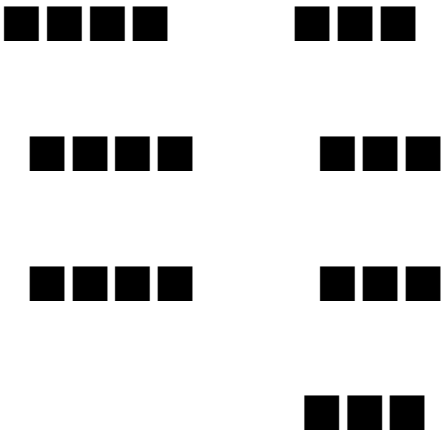

3 x 4 =12 4 x 3 =12

2) 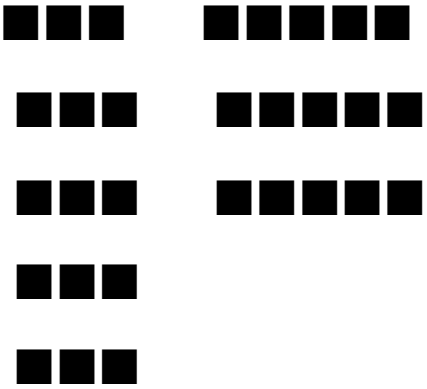

5 x 3 =15 3 x 5 =15

My Real Life

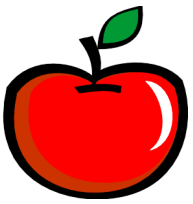

A) Maher picked 5 apples from each of the 2 rows in his garden. He used 3 apples to make fruit salad. How many apples does he have left?

Step 1: 5 x 2 = 10 apples

Step 2: 10 - 3 = 7 apples

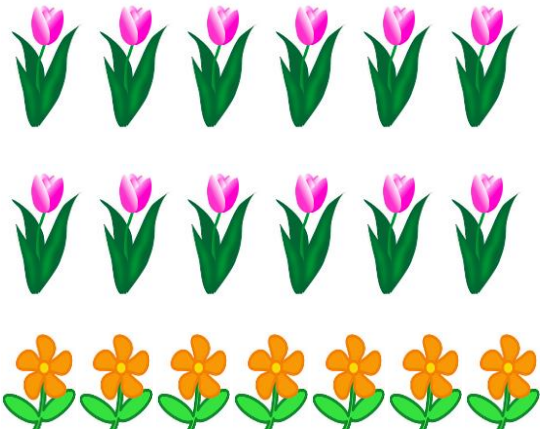

B) Nora planted 3 rows of 7 flowers each. How many flowers did Nora plant?

3 x 7 = 21 flowers