Name:_____

Model with Arrays

Write a multiplication sentence for each array.

1)

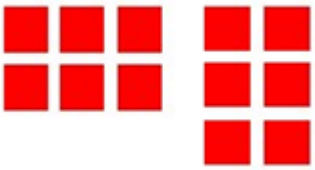

2)

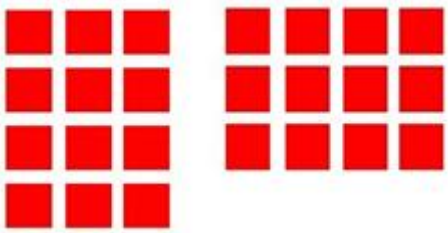

3)

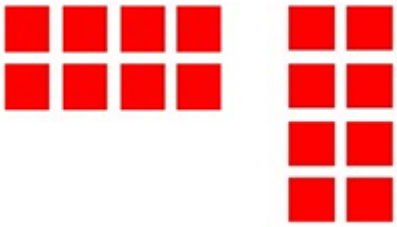

4)

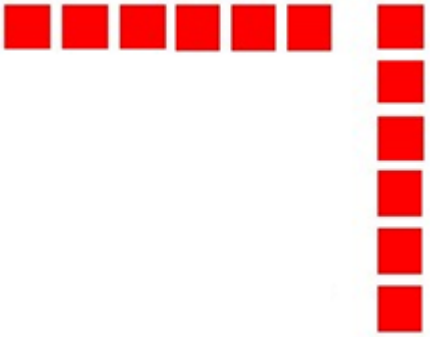