Name: _____

Circle

Exercise 1: Is the point (1, 2) is on the circle whose equation is $(x-2)^2+(y+1)^2=10$?

Exercise 2: Write the equation of the graph.

1)

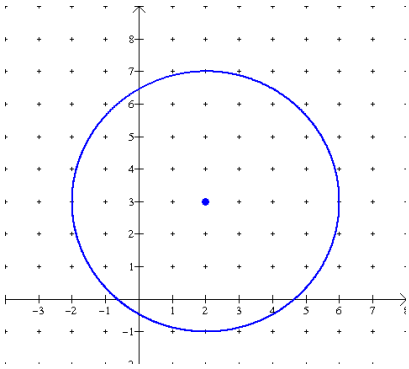

2)

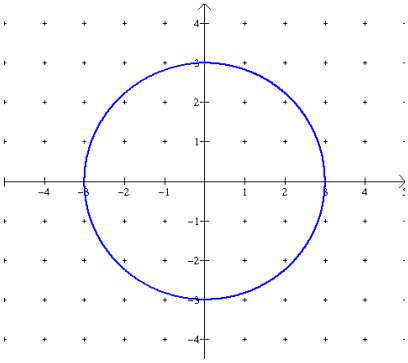

3)

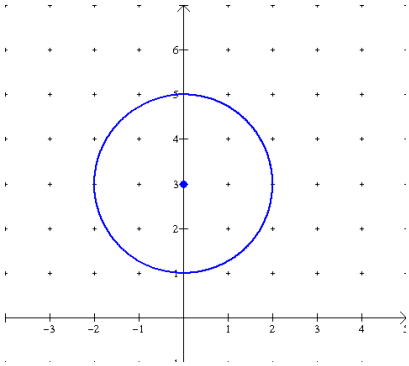

4)

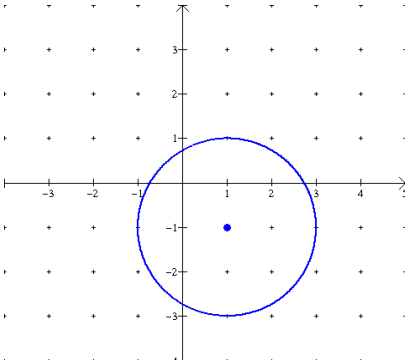

5)

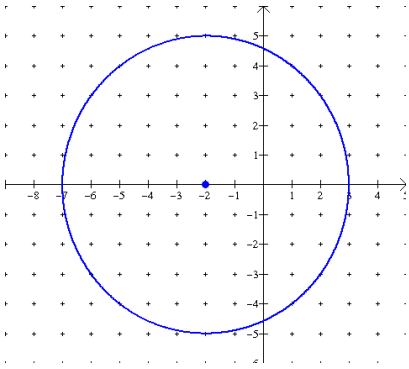

6)

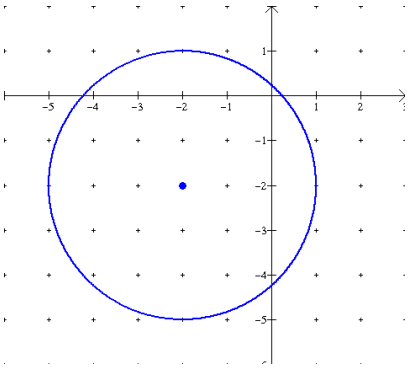