Name: _____

Similar Polygons

Exercise 1:

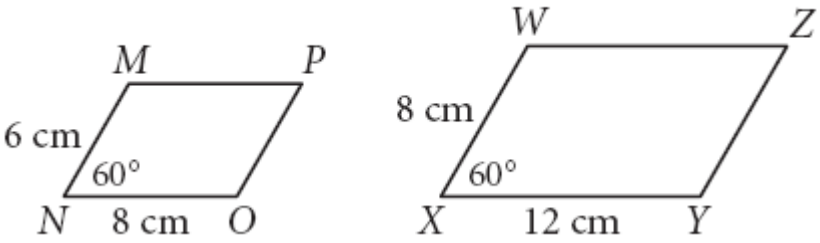

Determine whether parallelogram *MNOP* is similar to parallelogram *WXYZ*.

Exercise 2:

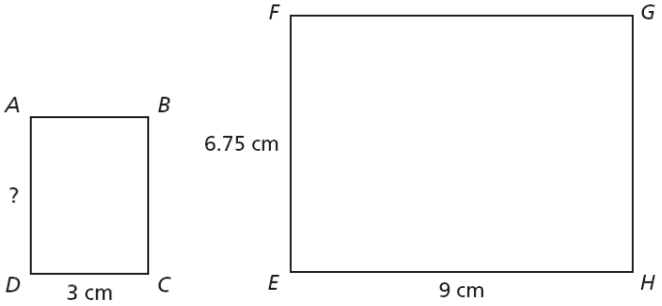

Rectangles *ABCD* and *EFGH* are similar. Find the length of side *AD*. Explain.

Exercise 3:

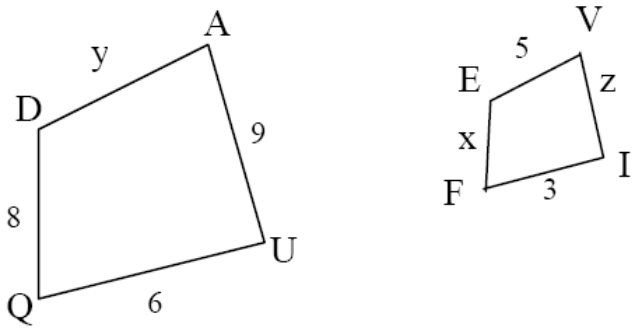

Given: Quadrilateral QUAD ~ quadrilateral FIVE

a) State the congruent angle pairs.
b) State the scale factor from quadrilateral QUAD to quadrilateral FIVE.
c) Find *x*, *y*, and *z*.
d) Find the ratio of the perimeter of quadrilateral QUAD to quadrilateral FIVE.